Year 3 Mental Maths

Name: _____ Date: _____

1.			9.		9 o'clock
2.		28 31	10.		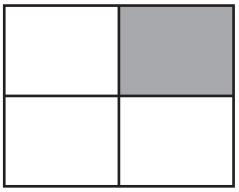
3.		90p £1	11.	25 mins	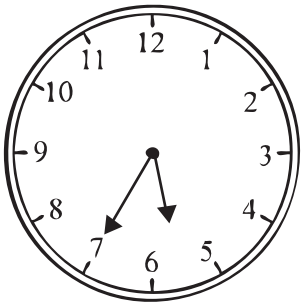
4.			12.		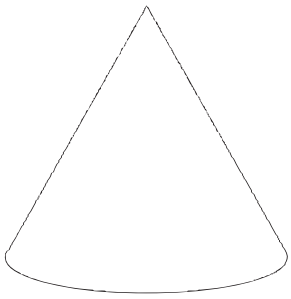
5.	..... 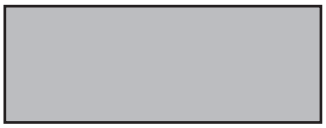		13.	£	2 10p coins 10 5p coins
6.		3 6 7	14.		
7.			15.	15cm 105cm 150cm 1500cm	
8.					

Block 1 Test 6